Experiment 1.1
Introduction to the Microscope

Name:_____

1.

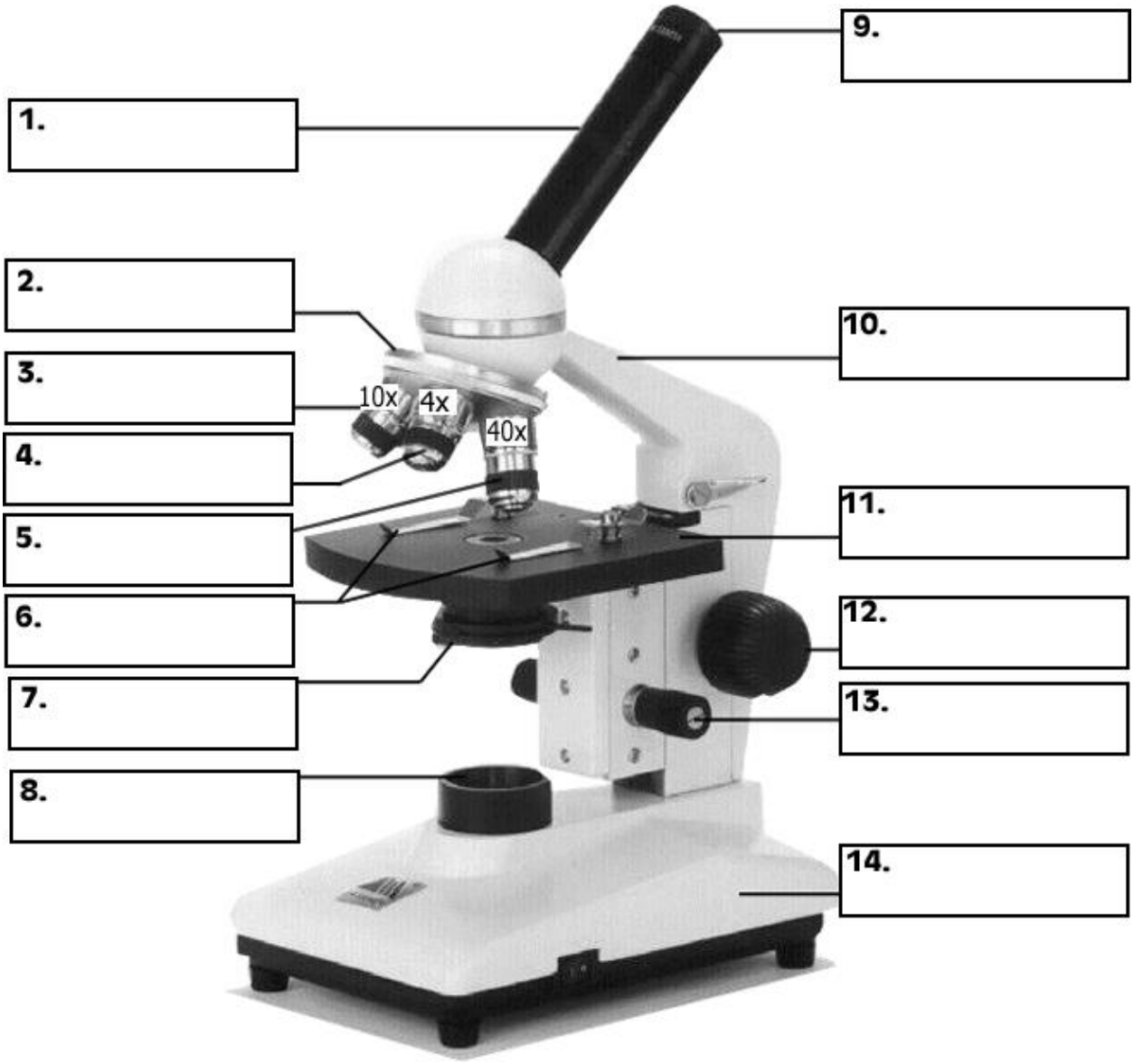

Label the parts of the microscope

Experiment 1.1
Introduction to the Microscope

Name:_____

2. Viewing the letter 'e'

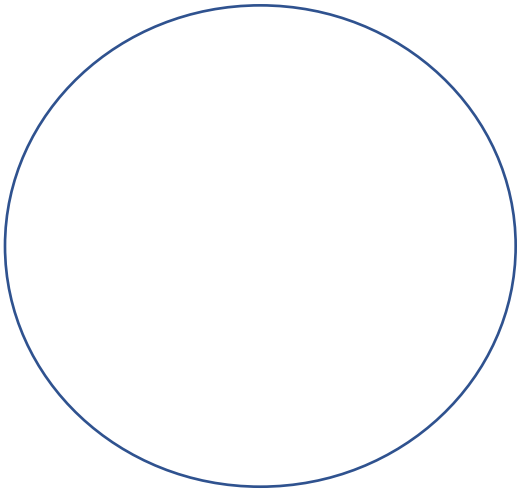

LETTER 'e' USING UNAIDED EYE

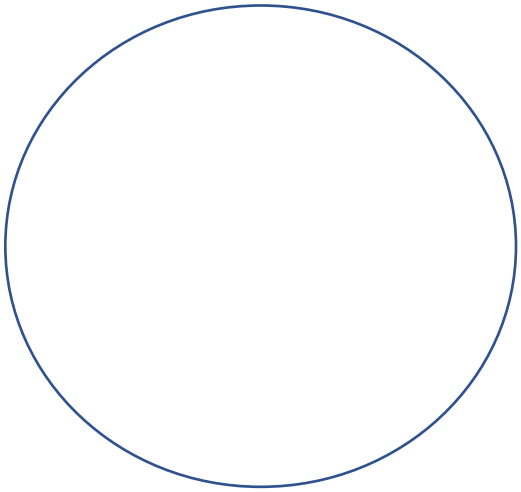

LETTER 'e' using 4X LENS

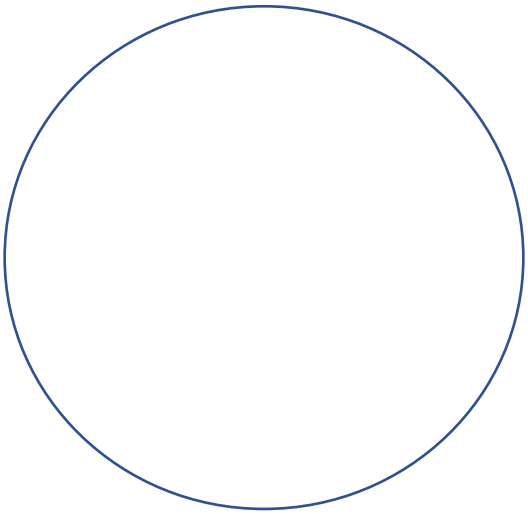

LETTER 'e' USING 10X LENS

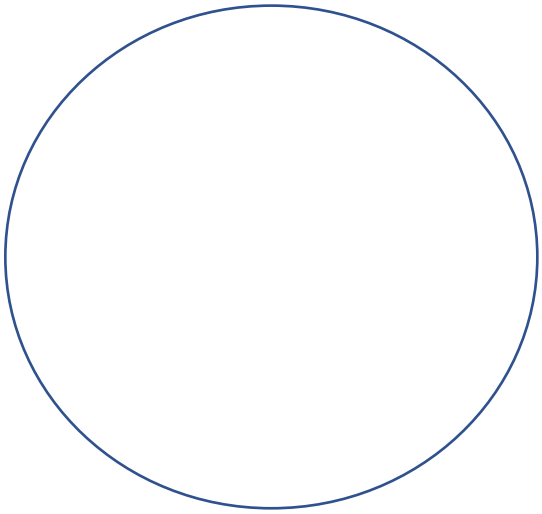

LETTER 'e' USING 40X LENS

Experiment 1.1
Introduction to the Microscope

Name:_____

3. Viewing a thread or strand of hair (circle one)

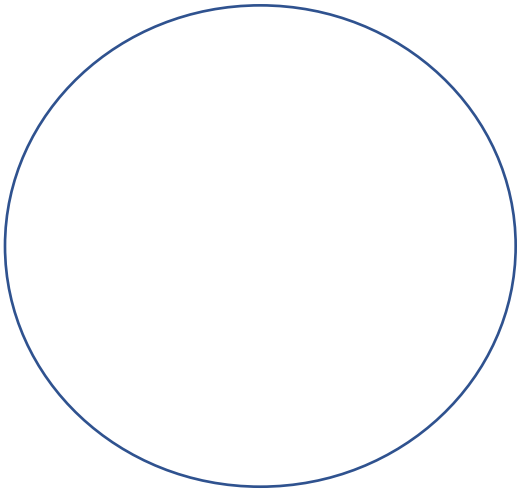

UNAIDED EYE

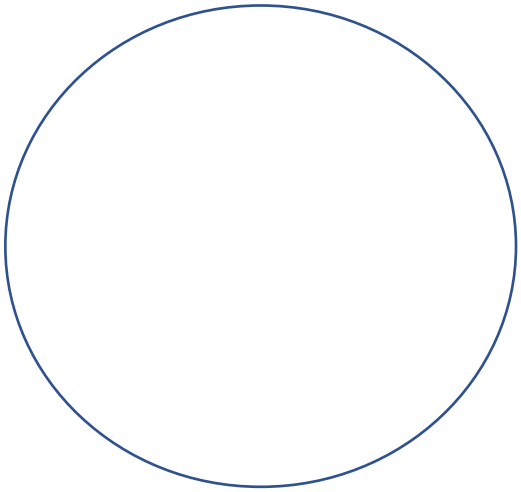

4X LENS

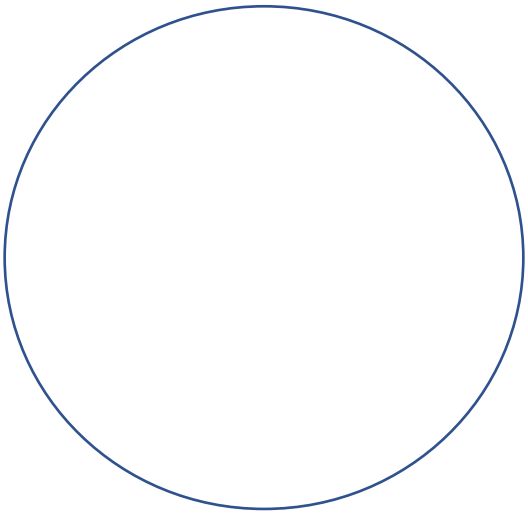

10X LENS

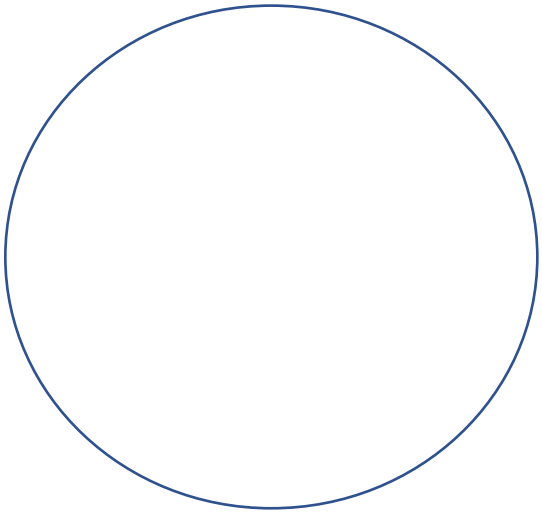

40X LENS

Experiment 1.1
Introduction to the Microscope

Name:_____

4. Viewing a plant cell: Zea Mays (corn) or ranunculus (flower) (circle one)

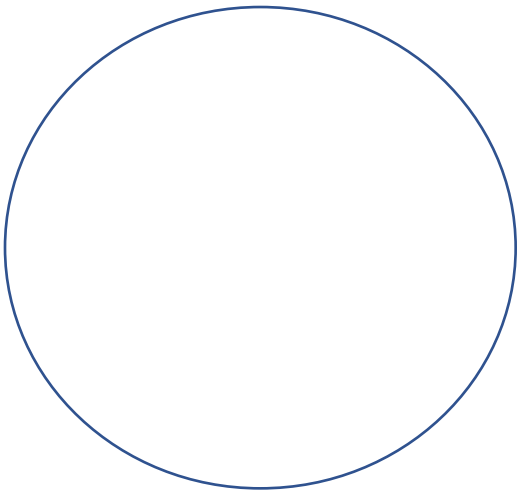

UNAIDED EYE

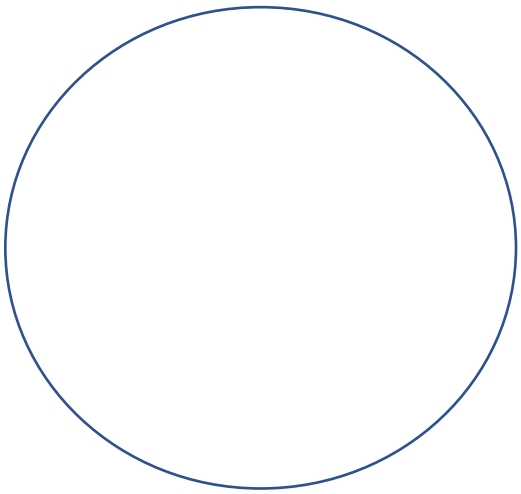

4X LENS

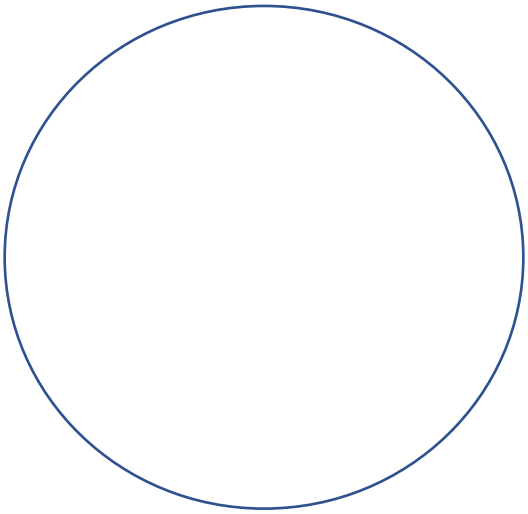

10X LENS

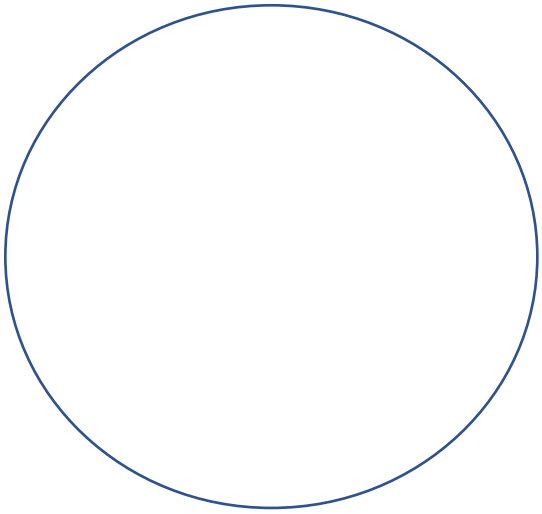

40X LENS